脳トレ　プリント No.1

一筆書き　問題

下の図をひと筆書きしてみましょう。

※　解答は一通りではない場合もあります。

1

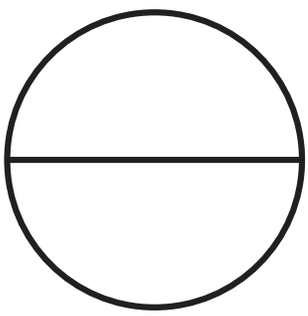

2

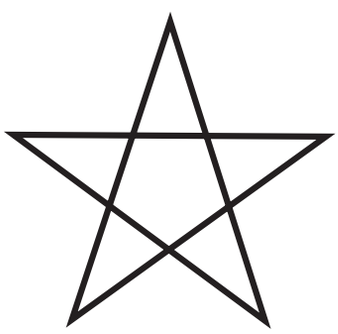

3

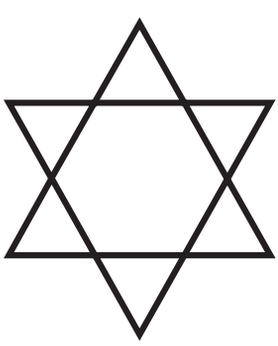

日付　年　月　日　名前

時間の記録　分　秒

折り紙 シニア
ORIGAMI SENIOR
https://origamijapan.net/senior

下の図をひと筆書きしてみましょう。

※　解答は一通りではない場合もあります。

4

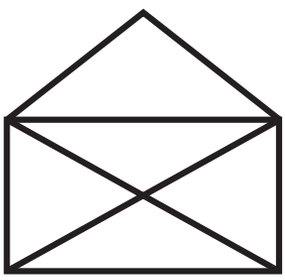

5

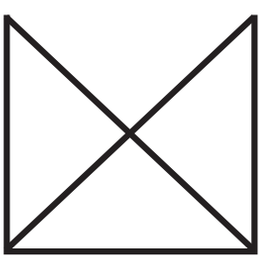

6

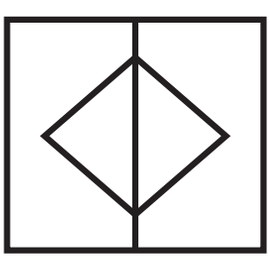

日付　年　月　日　名前

時間の記録　分　秒

脳トレ　プリントNo.3

一筆書き　問題

下の図をひと筆書きしてみましょう。

※　解答は一通りではない場合もあります。

7

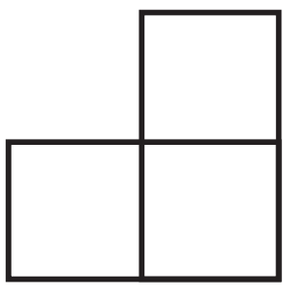

8

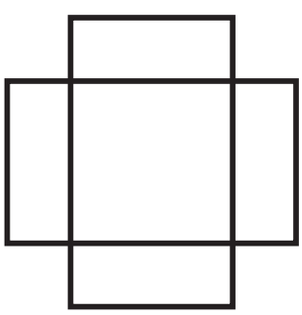

9

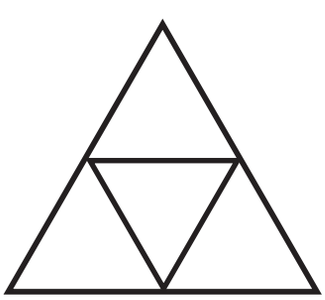

日付　　年　　月　　日　　名前

時間の記録　　分　　秒

折り紙 シニア
ORIGAMI SENIOR
https://origamijapan.net/senior

一筆書き　解答

1

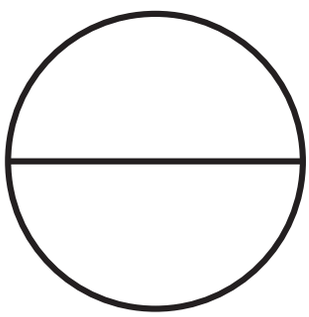

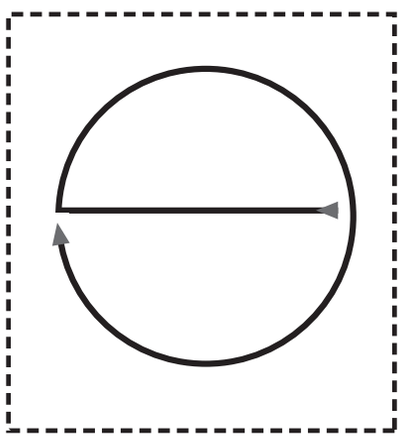

2

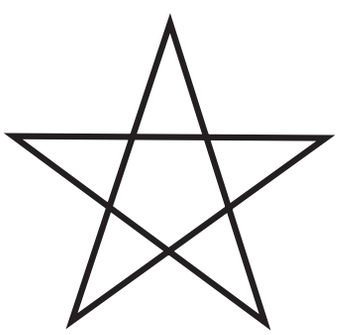

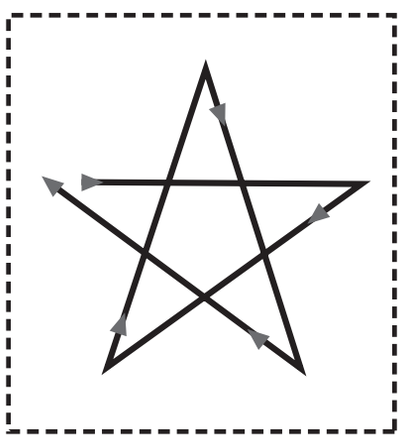

3

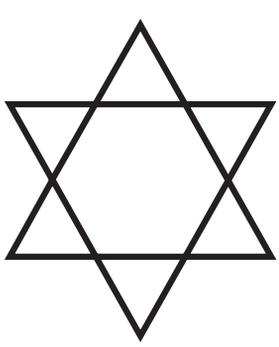

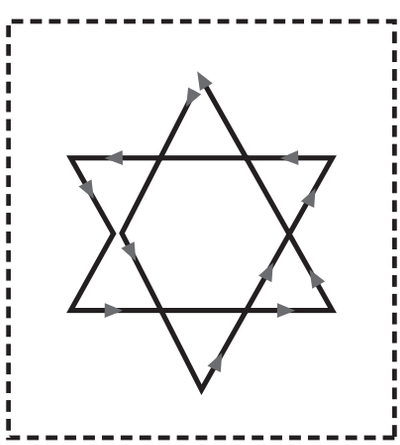

一筆書き　解答

4

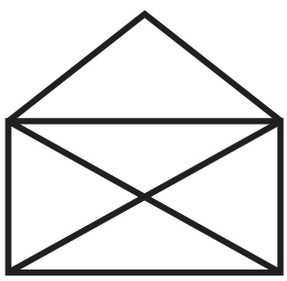

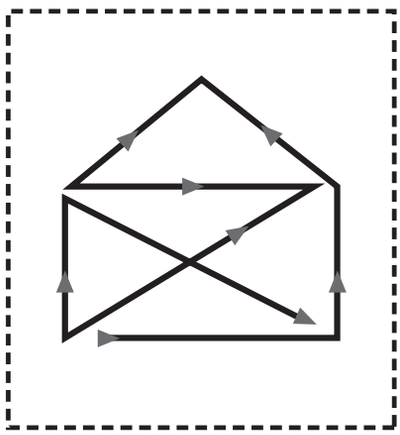

5

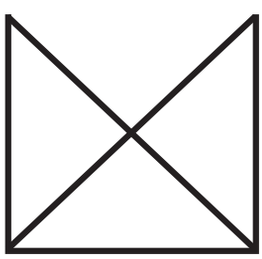

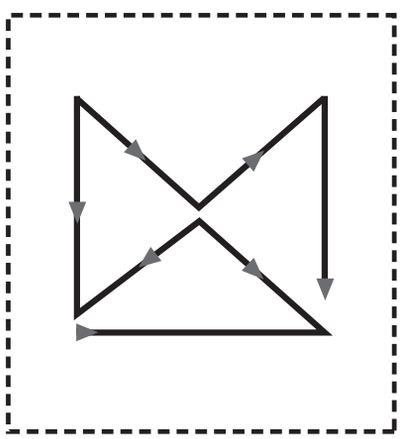

6

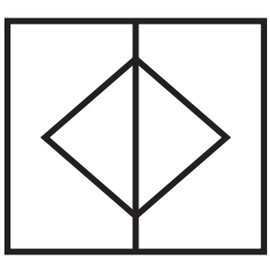

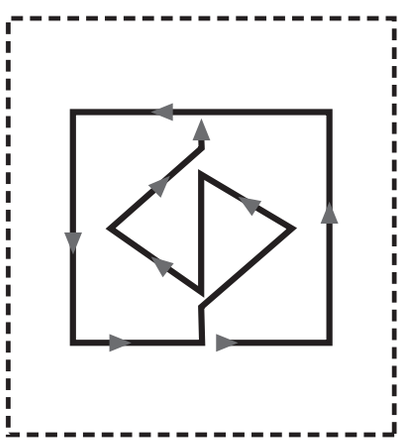

7

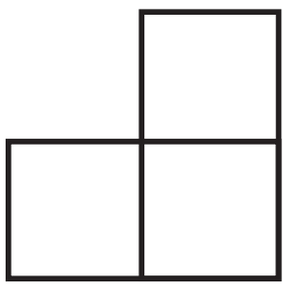

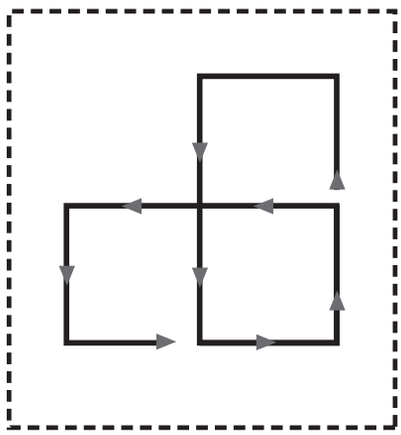

8

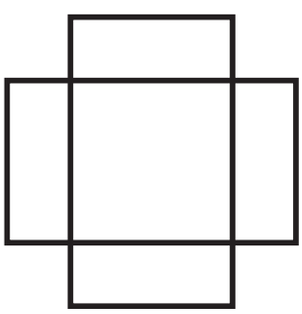

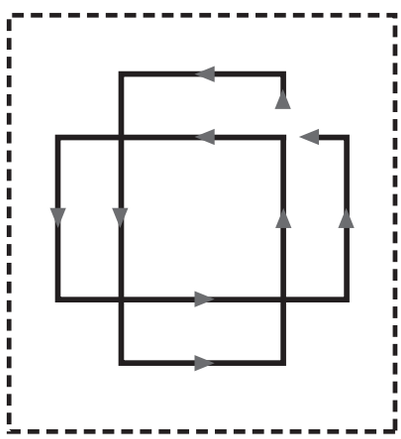

9

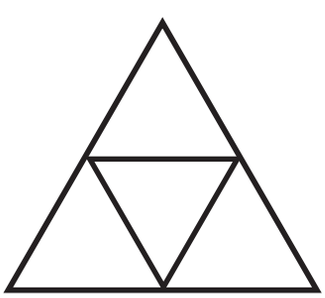

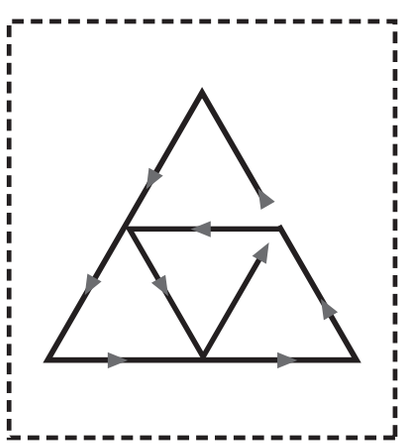